Thursday - Jumpstart

1 + 4 + 1 = 53 + 5 =	10 - 5 = 33 - 9 =
7 x 10 = 9 x 5 =	$\frac{1}{2}$ of 24 = $\frac{3}{4}$ of 12 =

Apply

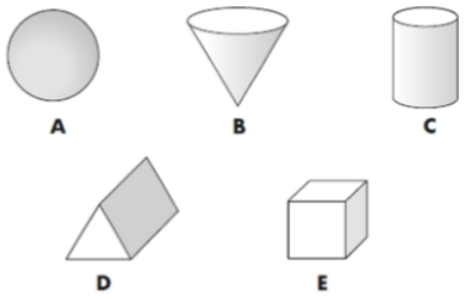

Which shape has exactly 5 faces?

Thursday Reading

LI: To retrieve information from the text.

Please answer the following questions in your exercise books.

1. In which ocean is the Mariana Trench?
2. Give two reasons why you can't dive to the bottom of the sea.
3. What does the anglerfish have on the top of its head?
4. How many rows of teeth does a frilled shark have?
5. Where does the Vampire Squid get its name from?
6. What is the bottom of the Mariana Trench called?
7. What is the name of the world's tallest mountain?

Maths - Thursday

LI: To understand measurement of liquid

Mild

1.

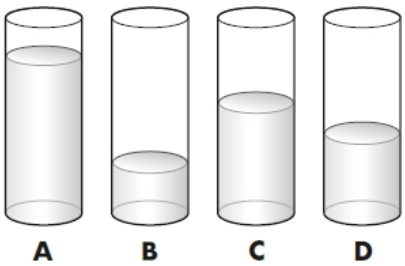

Sort the glasses from **least full** to **most full**.

least full ☐ ☐ ☐ ☐ most full

2.

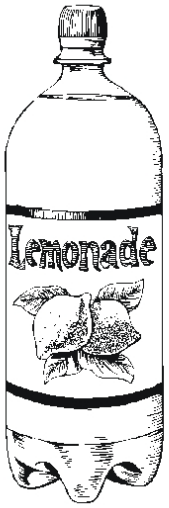

How much does the bottle hold?

Match the correct label to the bottle.

- **2** centimetres
- **2** kilograms
- **2** litres
- **2** metres
- **2** grams

3.

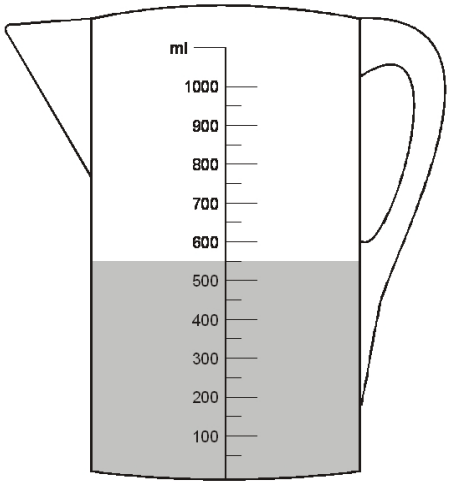

How many millilitres (ml) of water are in the jug?

Hot

1.

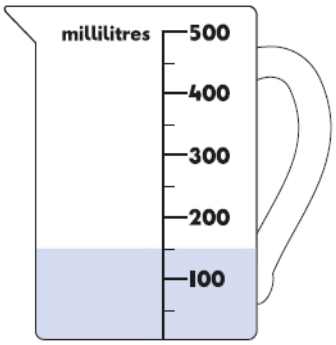

Kemi needs **450** millilitres of water.

How much **more** water does she needs to put in the jug?

☐ millilitres

2.

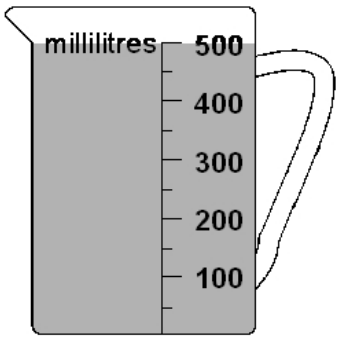

This jug has water in it.

Ravi pours **150 millilitres** of water out of this jug.

How much water will be left in the jug?

☐ mililitres

English - Thursday and Friday
LI: To write a recount.

Can you write a recount all about your experiences taking part in the Year 2 Home Winter Olympics? You can use the sentence starters below!

Earlier this week, …

First, I…/Then, / After that, / Later, / Next,

I felt...

I liked this because

- - -

My favourite event was…

I liked this because...